its end to permit stretching of the bolt while tap

what is an economical procedure for making the joints?

William Dyker
Naperville, IL

How is the 1.5 x 3½ x ½ angle shown in the figure